# SUMMER MATH PACKET

Ms. Freeman's Class

## Rising 6th Grade

## June-August, 2024

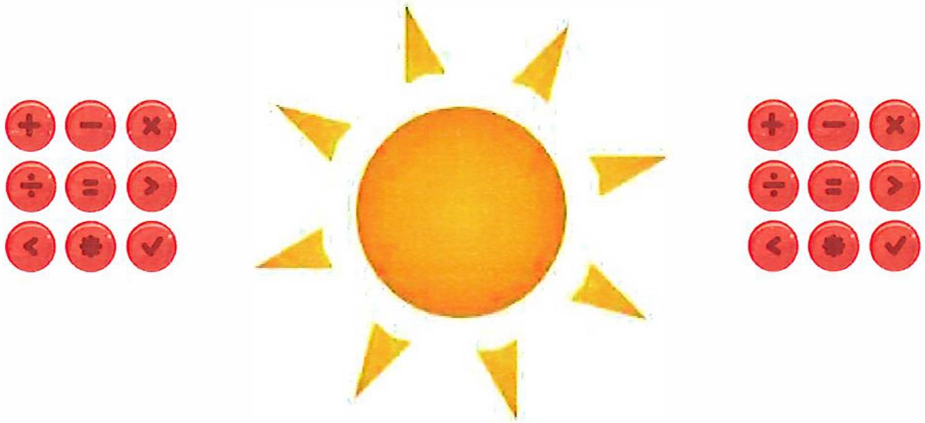

Name _____

Dear Students and Families -

This packet provides a range of activities that review the math skills we learned this past year. Students should look through the entire packet to see what topics are covered and that examples are provided for each section. (You can also review skills online with the video links we used in class.) Complete 2 pages each week (front and back of one page) in order to complete the packet by the first day of school. DO NOT WAIT UNTIL AUGUST to start! This should be a gentle review of skills to prepare you for a smooth start when we return in the Fall.

Parent signature: _____ Date: _____

Name _____

**Review 2**

# Adding and Subtracting Decimals

Find 1.7 + 2.45.

*Line up the decimal points.*

```
  1.7        1.70  ← Write zeros to
+ 2.45      + 2.45    show place value.
            4.15
              ↑ Place decimal point
                in answer.
```

Find 36.57 − 4.6.

*Line up the decimal points.*

```
  36.57      3~~6~~.~~5~~7   Write zeros to
 − 4.6      − 4.60  ← show place value.
             31.97
              ↑ Place decimal point
                in answer.
```

Find each sum or difference.

1. 2.65 + 13.30
2. 14.10 − 3.05
3. 744 + 36.2
4. 9 − 0.6
5. 8.97 + 66
6. 100 − 0.22
7. 6.8 + 237.29
8. 0.5 − 0.23

9. 15.4 − 8 = _____
10. 3 − 2.54 = _____
11. 1.34 + 4.1 = _____
12. 133.01 − 5.6 = _____
13. 448 + 1.75 + 80.3 = _____
14. 12.3 + 0.61 + 100 = _____

15. On the 3-days of their vacation, the Davis family traveled 417 mi, 45.3 mi, and 366.9 mi. How far did they travel all together? _____

16. Etta bought a calculator for $15. Glenn found the same model for $9.79. How much more did Etta pay than Glenn did? _____

© Scott Foresman Addison Wesley 6

Name _____

**Review 4**

# Multiplying with Decimals

Find 4.3 × 2.7.

| *Multiply as you would with whole numbers.* | *Count the number of decimal places in both factors. The total is the number of decimal places in the product.* |
|---|---|
| 2<br>4.3<br>× 2.7<br>301<br>860<br>1161 | 4.3 ← 1 decimal place<br>× 2.7 ← + 1 decimal place<br>11.61 ← 2 decimal places |

Find each product.

**1.** 14 × 8.8 = 112, 1120

**2.** 1.6 × .9

**3.** 0.4 × 3.2

**4.** 0.05 × 0.3

**5.** 2.15 × .8.3

**6.** 3.3 × 0.12

**7.** 0.51 × 4.2

**8.** 1.35 × 13

**9.** 23 × 0.47 = _____

**10.** 0.9 × 5 = _____

**11.** 168 × 2.25 = _____

**12.** 0.8 × 0.11 = _____

**13.** 20 × 20.2 = _____

**14.** 4.9 × 0.3 = _____

**15.** A roll of paper towels contained 250 sheets. Each sheet was 8.75 inches long. How long was the roll? _____

**16.** Tania bought 3 new sweaters. Each sold for $19.99. How much did she spend? _____

© Scott Foresman Addison Wesley 6

Name _____

**Review 6**

# Dividing with Decimals

Find 36.8 ÷ 16.

| | |
|---|---|
| Place the decimal point.<br>$\begin{array}{r} 2. \\ 16\overline{)36.8} \end{array}$ ← Think: $\begin{array}{r} 2 \\ 20\overline{)40} \end{array}$<br>Try 2 in the quotient. | $\begin{array}{r} 2.3 \\ 16\overline{)36.8} \\ -32 \\ 48 \\ -48 \\ 0 \end{array}$<br>Multiply 2 × 16.<br>Subtract. Bring down 8.<br>Multiply 3 × 16.<br>Subtract. |

Find each quotient.

1. $\begin{array}{r} 2. \\ 6\overline{)13.8} \\ -\boxed{1}\boxed{2} \\ \hline \boxed{.}\boxed{\phantom{0}} \\ -\boxed{\phantom{0}}\boxed{\phantom{0}} \\ \hline \boxed{\phantom{0}} \end{array}$

2. $6\overline{)131.4}$

3. $9\overline{)141.3}$

4. $5\overline{)388.5}$

5. $7\overline{)6.69.2}$

6. $28\overline{)263.2}$

7. $41\overline{)274.7}$

8. $7\overline{)34.23}$

9. 269.12 ÷ 8 = _____

10. 311.56 ÷ 4 = _____

11. 2,229.62 ÷ 46 = _____

12. 1,449.09 ÷ 81 = _____

13. A photographer bought 36 rolls of film for $136.44. What was the price of one roll? _____

14. Four students each ran 100 m in a 400-m relay race. The team's total time was 49.44 sec. Find the average time of each runner. _____

© Scott Foresman-Addison Wesley 6

Name _____

**Review 8**

# Interpreting Data

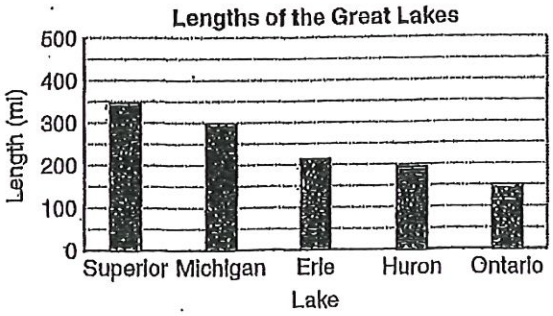

The **bar graph** shows the lengths in miles of the Great Lakes. Lengths of bars represent lengths of lakes.

Which is the shortest Great Lake?

The shortest lake is Lake Ontario.

Use the graphs to answer each question.

1.

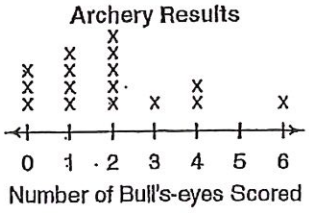

How many archers scored 4 bull's eyes?

_____

2. What was the most common number of bull's-eyes scored?

_____

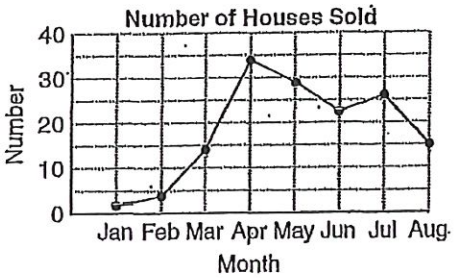


3. In which month were the most houses sold?

_____

4. In which month were about the same number sold as were sold in August?

_____

5.

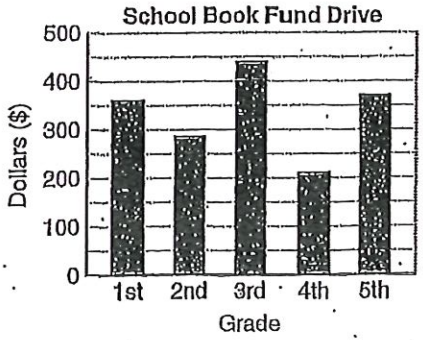

Which grades raised about the same amount for the school book drive?

_____

6. The school's goal was to raise $1,500. About how much did they raise in all?

_____

© Scott Foresman Addison Wesley 6

Name _____

R 9-1

# Geometric Ideas

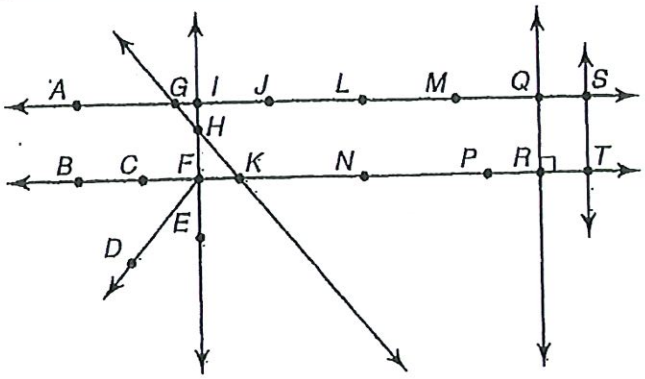


- A **line** is a straight path of points that goes on forever in two directions. Examples: $\overleftrightarrow{AS}$, $\overleftrightarrow{GK}$.
- A **ray** is a part of a line with one endpoint, extending forever in only one direction. Examples: $\overrightarrow{FD}$, $\overrightarrow{FB}$.
- A **line segment** is part of a line with two endpoints. Examples: $\overline{CF}$, $\overline{MQ}$.
- A **midpoint** is the point halfway between the endpoints of a line segment. Example: Point $L$ is halfway between points $J$ and $M$ on $\overline{JM}$.
- **Congruent line segments** are line segments that have the same length. Example: $\overline{QR}$ is congruent to $\overline{ST}$.
- **Parallel lines** are in the same plane but do not intersect. Example: $\overleftrightarrow{AS}$ is parallel to $\overleftrightarrow{BT}$.

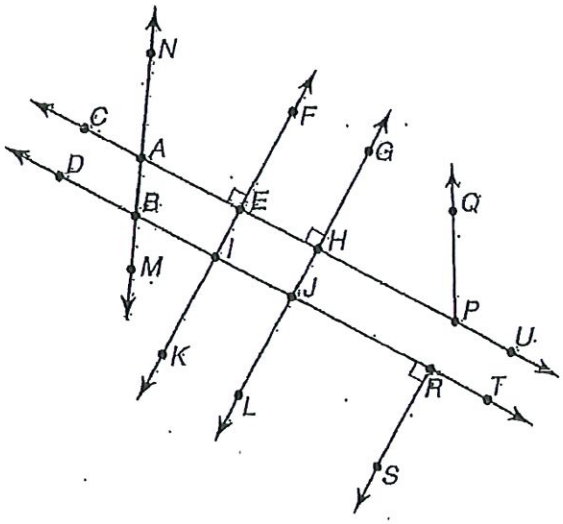

Use the diagram at the right. Name the following.

1. three line segments

_____

2. two parallel lines

_____

3. two lines that intersect $\overleftrightarrow{DT}$

_____

4. two congruent line segments

_____

5. two lines perpendicular to $\overleftrightarrow{BR}$

_____

6. two midpoints of line segments

_____

© Pearson Education, Inc. 6

5

Name _____

# Measuring and Drawing Angles

R 9-2

## How to measure an angle:

**Step 1** Place the protractor's center on the angle's vertex.

**Step 2** Place the 0° mark on one side of the angle.

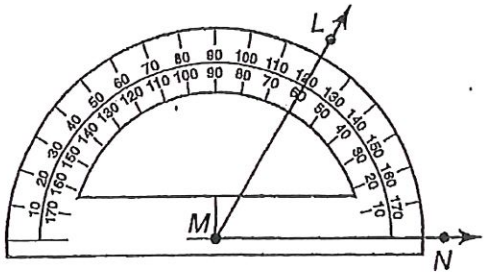


$LMN = 60°$

**Step 3** Use the scale beginning with the 0° mark to read the measurement where the other side of the angle crosses the protractor.

## How to draw an angle:

Draw an angle of 52°.

**Step 1** Draw a ray.

**Step 2** Place the protractor's center on the endpoint. Line up the ray with the 0° mark.

**Step 3** Using the scale with the 0° mark, place a point at 52°.

**Step 4** Draw the other ray.

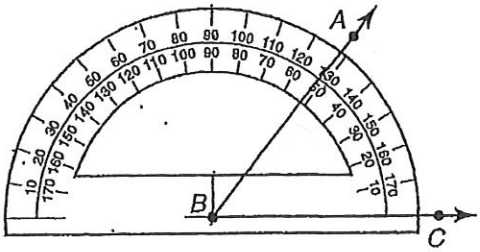


$\angle ABC = 52°$

Classify each angle as acute, right, obtuse, or straight. Then measure the angle.

1.

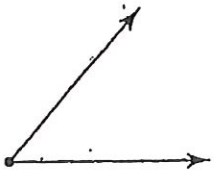

_____

2.

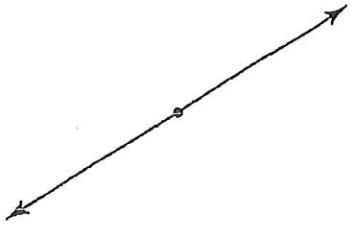

_____

Draw an angle with each measure.

3. 45°

4. 120°

© Pearson Education, Inc. 6

Name _____

**Review 10**

# Adding and Subtracting Fractions

Find $\frac{2}{3} + \frac{1}{6}$.

| | | | | | |
|---|---|---|---|---|---|
| 3 | 6 | 9 | 12 | 15 | Multiples of 3 |
| 6 | 12 | 18 | 24 | 30 | Multiples of 6 |

The least common denominator is 6.

Write equivalent fractions. $\frac{2}{3} = \frac{4}{6}$

Add. $+\frac{1}{6} = \frac{1}{6}$

$\frac{5}{6}$

Find $\frac{1}{4} - \frac{1}{5}$.

| | | | | | |
|---|---|---|---|---|---|
| 4 | 8 | 12 | 16 | 20 | Multiples of 4 |
| 5 | 10 | 15 | 20 | 25 | Multiples of 5 |

The least common denominator is 20.

Write equivalent fractions. $\frac{1}{4} = \frac{5}{20}$

Subtract. $-\frac{1}{5} = \frac{4}{20}$

$\frac{1}{20}$

Find each sum or difference.

1. $\frac{1}{4} + \frac{2}{3} =$ _____

| | | | |
|---|---|---|---|
| 4 | | | |
| 3 | | | |

2. $\frac{11}{12} - \frac{5}{6} =$ _____

| | | | |
|---|---|---|---|
| 12 | | | |
| 6 | | | |

3. $\frac{1}{3} + \frac{4}{9} =$ _____

| | | | |
|---|---|---|---|
| | | | |
| | | | |

4. $\frac{3}{7} + \frac{2}{7} =$ _____

5. $\frac{11}{12} - \frac{5}{12} =$ _____

6. $\frac{1}{2} + \frac{1}{3} =$ _____

7. $\frac{1}{3} - \frac{1}{5} =$ _____

8. $\frac{3}{8} - \frac{1}{6} =$ _____

9. $\frac{3}{5} + \frac{3}{10} =$ _____

10. $\frac{1}{2} + \frac{2}{5} =$ _____

11. $\frac{2}{3} - \frac{1}{4} =$ _____

12. Meg practiced the piano for $\frac{5}{12}$ hr. She did homework for $\frac{3}{4}$ hr. How much longer did she do homework than she practiced the piano? _____

© Scott Foresman Addison Wesley 6

Name _____

# Adding Mixed Numbers

R 4-5

To add mixed numbers, you can add the fractional parts to the whole number parts, and then simplify.

Find $2\frac{2}{4} + 3\frac{1}{4}$.

The fractions have a common denominator. Add the fractions. Then add the whole numbers.

$$\begin{array}{r} 2\frac{2}{4} \\ +3\frac{1}{4} \\ \hline 5\frac{3}{4} \end{array}$$

Find $3\frac{2}{3} + 4\frac{1}{9}$.

Write equivalent fractions with the LCD.

$$\begin{array}{r} 3\frac{2}{3} = 3\frac{6}{9} \\ +4\frac{1}{9} = 4\frac{1}{9} \\ \hline \end{array}$$

Add the whole numbers. Add the fractions. Simplify if possible.

$$\begin{array}{r} 3\frac{6}{9} \\ +4\frac{1}{9} \\ \hline 7\frac{7}{9} \end{array}$$

Find $4 + 3\frac{3}{5}$.

Add the whole numbers; then add the fraction.

$$\begin{array}{r} 4 \\ +3\frac{3}{5} \\ \hline 7\frac{3}{5} \end{array}$$

Find each sum. Simplify your answer.

1. $2\frac{1}{5} + 2\frac{3}{5} =$ _____
2. $4\frac{2}{3} + 1\frac{1}{6} =$ _____
3. $5\frac{3}{5} + \frac{3}{10} =$ _____
4. $8\frac{5}{8} + 1\frac{5}{12} =$ _____
5. $6\frac{1}{4} + 11\frac{3}{8} =$ _____
6. $7 + 8\frac{1}{3} =$ _____
7. In 2001, the men's indoor pole vault record was $20\frac{1}{6}$ ft. The women's record for the indoor pole vault was $15\frac{5}{12}$ ft. What is the combined height of the two records? _____
8. **Writing in Math** How high is a stack of library books if one book is $1\frac{3}{8}$ in. high, the second book is $1\frac{5}{6}$ in. high, and the third is $2\frac{1}{3}$ in. high? Explain how you solved this problem.

_____

_____

_____

© Pearson Education, Inc. 6

Name _____

**Review 12**

# Subtracting Mixed Numbers

Subtract $3\frac{2}{3} - 2\frac{1}{6}$.

| *Write equivalent fractions.* | *Subtract the fractions.* | *Subtract the whole numbers. Simplify.* |
|---|---|---|
| $3\frac{2}{3} = 3\frac{4}{6}$<br>$-\ 2\frac{1}{6} = 2\frac{1}{6}$<br>The LCD of 3 and 6 is 6. | $3\frac{2}{3} = 3\frac{4}{6}$<br>$-\ 2\frac{1}{6} = 2\frac{1}{6}$<br>$\frac{3}{6}$ | $3\frac{2}{3} = 3\frac{4}{6}$<br>$-\ 2\frac{1}{6} = 2\frac{1}{6}$<br>$1\frac{3}{6} = 1\frac{1}{2}$ |

Find each difference. Simplify.

1. $3\frac{1}{3} = 3\frac{5}{15}$
   $-\ 2\frac{1}{5} = 2\frac{3}{15}$

2. $2\frac{1}{3} = 2\frac{2}{6}$
   $-\ 1\frac{1}{6} = 1\frac{1}{6}$

3. $3\frac{2}{3}$
   $-\ 2\frac{1}{3}$

4. $6\frac{5}{8}$
   $-\ 2\frac{1}{8}$

5. $3\frac{7}{10}$
   $-\ 1\frac{2}{5}$

6. $7\frac{7}{8}$
   $-\ 2\frac{3}{4}$

7. $3\frac{3}{4}$
   $-\ 2\frac{1}{6}$

8. $5\frac{5}{6}$
   $-\ 1\frac{1}{8}$

9. $2\frac{2}{3} - 1\frac{1}{4} =$ _____

10. $4\frac{3}{4} - 4\frac{2}{5} =$ _____

11. $2\frac{1}{3} - 1\frac{2}{3} =$ _____

12. $4\frac{4}{9} - 3\frac{2}{3} =$ _____

13. $3\frac{3}{8} - 2\frac{5}{6} =$ _____

14. $5\frac{1}{3} - 2\frac{5}{8} =$ _____

15. Greg found two rocks for his collection. One weighed $4\frac{1}{4}$ lb and the other weighed $2\frac{7}{8}$ lb. Find the difference in weights. _____

© Scott Foresman Addison Wesley 6

Name _____

# Multiplying Fractions

R 5-2

Find $\frac{3}{4} \times \frac{2}{7}$.

### One Way

Draw a picture. Simplify if possible.

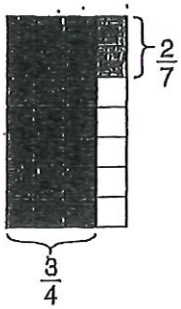


6 of the 28 squares have overlapping shading.

So, $\frac{3}{4} \times \frac{2}{7} = \frac{6}{28}$.

Simplify $\frac{6}{28}$ to $\frac{3}{14}$.

### Another Way

Multiply the numerators and denominators. Simplify if possible.

$$\frac{3}{4} \times \frac{2}{7}$$
$$= \frac{3 \times 2}{4 \times 7} = \frac{6}{28}$$
$$= \frac{3}{14}$$

### Simplify First

Find the GCF of any numerator and any denominator.

The GCF of 2 and 4 is 2. Divide 2 and 4 by the GCF.

$$\frac{3}{\underset{2}{\cancel{4}}} \times \frac{\overset{1}{\cancel{2}}}{7} = \frac{3}{14}$$

Write an equation for each picture.

1. 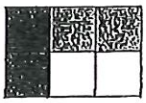

_____

2. 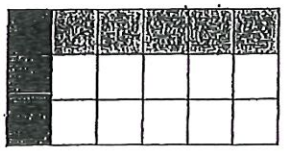

_____

Find each product. Simplify if possible.

3. $\frac{6}{8} \times \frac{1}{3} =$ _____

4. $\frac{5}{6} \times \frac{7}{10} =$ _____

5. $\frac{4}{5} \times \frac{3}{8} =$ _____

6. $\frac{1}{2} \times \frac{4}{9} =$ _____

7. **Number Sense** Can you simplify before multiplying $14 \times \frac{25}{27}$? Explain.

_____

_____

© Pearson Education, Inc. 6

10

Name _____

# Multiplying Mixed Numbers

R 5-4

**How to find the product of two mixed numbers:**

Find $3\frac{2}{3} \times 4\frac{1}{2}$.

**Step 1**

Estimate by rounding.

$$3\frac{2}{3} \times 4\frac{1}{2}$$
$$\downarrow \qquad \downarrow$$
$$4 \times 5 = 20$$

Then write each mixed number as an improper fraction.

$$3\frac{2}{3} \times 4\frac{1}{2}$$
$$\downarrow \qquad \downarrow$$
$$\frac{11}{3} \times \frac{9}{2}$$

**Step 2**

Look for common factors and simplify.

$$\frac{11}{\cancel{3}_{1}} \times \frac{\cancel{9}^{3}}{2} = \frac{11}{1} \times \frac{3}{2}$$

**Step 3**

Multiply. Write the product as a mixed number.

$$\frac{11}{1} \times \frac{3}{2} = \frac{33}{2} = 16\frac{1}{2}$$

$16\frac{1}{2}$ is close to 20, so the answer is reasonable.

Find each product. Simplify if possible.

1. $2\frac{3}{4} \times 3\frac{1}{2} =$ _____
2. $2\frac{1}{5} \times 2\frac{2}{3} =$ _____
3. $6 \times 3\frac{1}{4} =$ _____
4. $1\frac{2}{5} \times 3\frac{1}{4} =$ _____
5. $4\frac{1}{2} \times 16 =$ _____
6. $1\frac{3}{8} \times 2\frac{1}{2} =$ _____
7. **Number Sense** Is $2 \times 17\frac{5}{6}$ greater than or less than 36? Explain.

_____

_____

_____

_____

© Pearson Education, Inc. 6

Name _____

# Customary Measurement

R 10-1

**Units of Length**

| | |
|---|---|
| foot (ft) | 1 ft = 12 in. |
| yard (yd) | 1 yd = 3 ft |
| | 1 yd = 36 in. |
| mile (mi) | 1 mi = 5,280 ft |
| | 1 mi = 1,760 yd |

**Units of Capacity**

| | |
|---|---|
| cup (c) | 1 c = 8 fluid ounces (oz) |
| pint (pt) | 1 pt = 2 c |
| quart (qt) | 1 qt = 2 pt |
| gallon (gal) | 1 gal = 4 qt |

**How to change from one unit of measurement to another:**

To change from larger units to smaller units in the customary system, you have to multiply.

120 yd = _____ ft

1 yd = 3 ft

120 × 3 ft = 360 ft

120 yd = 360 ft

To change from smaller units to larger ones, you have to divide.

256 oz = _____ c

1 c = 8 oz

256 ÷ 8 = 32

256 oz = 32 c

Complete.

1. 36 in. = _____ ft
2. 4 qt = _____ c
3. 5 lb = _____ oz
4. 39 ft = _____ yd
5. 1.5 mi = _____ ft
6. 3.5 gal = _____ qt
7. 2 T = _____ lb
8. 16 pt = _____ qt
9. 64 oz = _____ lb
10. 3 yd = _____ in.
11. 4 gal = _____ pt
12. 55 yd = _____ ft
13. 6.5 lb = _____ oz
14. 20 pt = _____ gal
15. 4.5 qt = _____ c
16. 205 yd = _____ ft
17. **Reasoning** A vendor at a festival sells soup for $1.25 per cup or $3.75 per quart. Which is the better buy?

_____

© Pearson Education, Inc. 6

Name _____

**Review 16**

# Perimeter

**Perimeter** is the distance around a shape.

| | |
|---|---|
| You can add the lengths of all the sides or you can multiply the sum of the length and the width by 2 to find the perimeter of a rectangle.<br>25 in.<br>9 in.<br>$p$ = 25 in. + 9 in. + 25 in. + 9 in. = 68 in.<br>or $p = 2 \times$ (25 in. + 9 in.) = 68 in. | If only one side of a figure is given, then all sides have the same length.<br>5 cm<br>$p$ = 5 cm + 5 cm + 5 cm + 5 cm = 20 cm<br>or $p = 4 \times 5$ cm = 20 cm |

1. Find the perimeter of the rectangle.

8 m
6 m

$p$ = ___ + ___ + ___ + ___ = ___ m

2. Find the perimeter of the square.

3 in.

$p$ = ___ × ___ = ___ in.

Find the perimeter of each figure.

3. 1 ft, 3 ft _____

4. 2 m, 3 m, 4 m _____

5. 12 in. _____

6. 4.5 yd _____

7. $2\frac{1}{4}$ in., $1\frac{1}{4}$ in. _____

8. 24 cm, 20 cm, 12 cm, 14 cm _____

9. 5 in., 4 in., 7 in., 4 in. _____

10. 8 m _____

© Scott Foresman Addison Wesley 6

11. A flower garden is in the shape of an equilateral triangle. Each side measures $15\frac{3}{8}$ ft. What is the garden's perimeter? _____

15

Name _____

# Area of Squares and Rectangles

R 10-8

You can use formulas to find the area of a square or rectangle.

Find the area of a square that is 7.2 m on each side.

Use the formula $A = s^2$.

$A = (7.2)^2$

$A = 51.84$

The area is 51.84 $m^2$.

Find the area of a rectangle with a length ($l$) of 4 cm and a width ($w$) of 12 cm.

Use the formula $A = l \times w$.

$A = 4 \times 12$

$A = 48$

The area is 48 $cm^2$.

Find the area of each figure.

1. 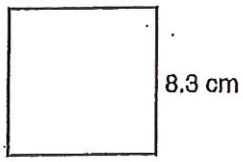


_____

2. 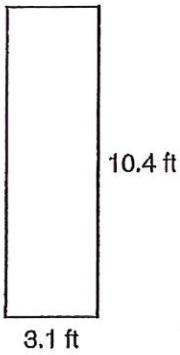


_____

3. 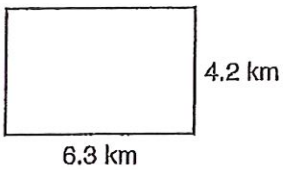


_____

4. 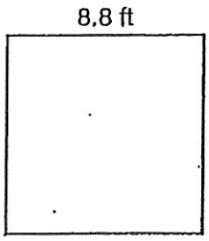


_____

5. **Reasoning** What is the length of a rectangle that has an area of 120 $ft^2$ and a width of 8 ft? _____

6. **Number Sense** What is the area of a square that is 12.4 cm on each side? _____

16

© Pearson Education, Inc. 6

Name _____

**Review 18**

# Ratio and Proportion

You can use **ratios** to compare two quantities.

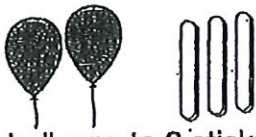

**2** balloons to **3** sticks

You can write ratios as:

words 2 to 3

with a colon 2:3

as a fraction $\frac{2}{3}$

A statement that two ratios are equal is called a **proportion.**

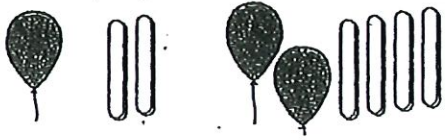

$\frac{\textbf{1}\text{ balloon}}{\textbf{2}\text{ sticks}} = \frac{\textbf{2}\text{ balloons}}{\textbf{4}\text{ sticks}}$

$\frac{1}{2} = \frac{1 \times 2}{2 \times 2} = \frac{2}{4}$

$\frac{1}{2} = \frac{2}{4}$ is a proportion.

Write each ratio. Use words, a colon, or a fraction.

1.

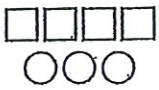

Write the ratio of squares to circles.

_____

2. The Computer Club has 20 girls and 15 boys. Write the ratio of girls to boys in the club.

_____

Tell if the ratios form a proportion. Write yes or no.

3. $\frac{3}{4}$ $\frac{9}{12}$ _____ 4. $\frac{1}{3}$ $\frac{2}{9}$ _____ 5. $\frac{3}{5}$ $\frac{6}{10}$ _____ 6. $\frac{4}{6}$ $\frac{8}{18}$ _____

Complete each table so that all ratios are equal.

7.

| | | | |
|---|---|---|---|
| 3 | 6 | 9 | 12 |
| 5 | | | |

8.

| | | | |
|---|---|---|---|
| 2 | | | |
| 7 | 21 | 42 | 63 |

9.

| | | | |
|---|---|---|---|
| 4 | | 20 | |
| 5 | 10 | | 50 |

10. The ratio of the width to the length of a painting is 3 to 7. If the painting is 42 in. long, how wide is it? _____

11. The ratio of the number of moons the planet Neptune has to the number that Saturn has is 4 to 9. Saturn has 18 moons. How many moons does Neptune have? _____

© Scott Foresman Addison Wesley 6

Name _____

# Fractions, Decimals, and Percents

R 7-2

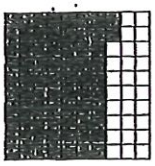

Fractions, decimals, and percents all name parts of a whole. The grid to the right has 72 out of 100 squares shaded.

72 out of 100 are shaded. As a fraction, that is $\frac{72}{100}$. As a decimal, that is 0.72. As a percent, that is 72%.

Write 40% as a fraction and decimal.

$40\% = \frac{40}{100} = 0.40$

The decimal point moves two places to the left.

Write 0.3% as a fraction and decimal.

$0.3\% = \frac{0.3}{100} = 0.003$

The decimal point moves two places to the left. Fill in any spaces with zeros.

Write 0.47 as a fraction and percent.

$0.47 = \frac{47}{100} = 47\%$

Write $\frac{3}{4}$ as a decimal and percent.

You can use a proportion:

$\frac{3}{4} = \frac{n}{100}$

$\frac{4n}{4} = \frac{300}{4}$

$n = 75$

So, $\frac{3}{4} = 0.75 = 75\%$.

Write each in two other ways.

1. $\frac{2}{10}$ _____; _____
2. $\frac{23}{100}$ _____; _____
3. $\frac{7}{10}$ _____; _____
4. 97% _____; _____
5. 16% _____; _____
6. 52% _____; _____
7. 0.04 _____; _____
8. 0.35 _____; _____
9. **Number Sense** Sheila got 87% of the problem correct. Patrick got $\frac{91}{100}$ correct. Who scored higher? _____

© Pearson Education, Inc. 6

# Answers and Options for Further Review

## REVIEW 1

1. 201
2. 615
3. 1,109
4. 179
5. 198
6. 980
7. 564
8. 90
9. 31
10. 109
11. 279
12. 221
13. 588
14. 1,301
15. 1,296
16. 2,109
17. 491 cards

## REVIEW 2

1. 15.95
2. 11.05
3. 780.2
4. 8.4
5. 74.97
6. 99.78
7. 244.09
8. 0.27
9. 7.4
10. 0.46
11. 5.44
12. 127.41
13. 530.05
14. 112.91
15. 829.2 mi
16. $5.21

## REVIEW 3

1. 646
2. 2,408
3. 328
4. 1,196
5. 9,072
6. 7,770
7. 39,195
8. 74,304
9. 5,940
10. 8,800
11. 20,979
12. 49,680
13. 440
14. 640
15. 3,620
16. 4,896 lb
17. 504 miles

## REVIEW 4

1. 123.2
2. 14.4
3. 1.28
4. 0.015
5. 17.845
6. 0.396
7. 2.142
8. 17.55
9. 10.81
10. 4.5
11. 378
12. 0.088
13. 404
14. 1.47
15. 2,187.5 in.
16. $59.97

## REVIEW 5

1. 19
2. 66
3. 83
4. 226
5. 319
6. 35
7. 47
8. 35
9. 58
10. 83
11. 40
12. 145
13. 102
14. 365
15. 19 points per game

© Scott Foresman • Addison Wesley 6

## REVIEW 6

1. 2.3
2. 21.9
3. 15.7
4. 77.7
5. 95.6
6. 9.4
7. 6.7
8. 4.89
9. 33.64
10. 77.89
11. 48.47
12. 17.89
13. $3.79 per roll
14. 12.36 sec

## REVIEW 7

1. division; 33 teams
2. addition; 450.25 lb
3. subtraction; $48.05
4. division; $0.60 per minute
5. multiplication; $4.74

## REVIEW 8

1. 2 archers
2. 2 bull's eyes
3. April
4. March
5. 1st and 5th
6. About $1,600–$1,700

## REVIEW 9

1. intersecting and perpendicular
2. parallel
3. intersecting
4. straight
5. obtuse
6. acute
7. right
8. obtuse
9. right
10. straight
11. acute

## REVIEW 10

1. $\frac{11}{12}$
2. $\frac{1}{12}$
3. $\frac{7}{9}$
4. $\frac{5}{7}$
5. $\frac{1}{2}$
6. $\frac{5}{6}$
7. $\frac{2}{15}$
8. $\frac{5}{24}$
9. $\frac{9}{10}$
10. $\frac{9}{10}$
11. $\frac{5}{12}$
12. $\frac{1}{3}$ hour

©Scott Foresman • Addison Wesley 6.

## REVIEW 15

1. 108
2. 5
3. 300
4. $\frac{1}{2}$
5. 100
6. 40,000
7. 5,000
8. 2,640
9. 104
10. 4,300
11. 25,000
12. $1\frac{2}{3}$
13. 6.7
14. Yes, by 1.2 oz

## REVIEW 16

1. 28
2. 12
3. 8 ft
4. 9 m
5. 72 in.
6. 13.5 yd
7. 7 in.
8. 88 cm
9. 20 in.
10. 48 m
11. $46\frac{1}{8}$ ft

## REVIEW 17

1. 63 $in^2$
2. 5 $ft^2$
3. 72 $m^2$
4. 32 $in^2$
5. 46.5 $cm^2$
6. $6\frac{1}{4}$ $ft^2$
7. 40 $in^2$
8. 180 $mm^2$
9. 4.5 $yd^2$
10. 25 $ft^2$
11. 75,000 $yd^2$

## REVIEW 18

1. $\frac{4}{3}$
2. $\frac{4}{3}$
3. yes
4. no
5. yes
6. no
7.

| | | | |
|---|---|---|---|
| 3 | 6 | 9 | 12 |
| 5 | 10 | 15 | 20 |

8.

| | | | |
|---|---|---|---|
| 2 | 6 | 12 | 18 |
| 7 | 21 | 42 | 63 |

9.

| | | | |
|---|---|---|---|
| 4 | 8 | 20 | 40 |
| 5 | 10 | 25 | 50 |

10. 18 in.
11. 8 moons

## REVIEW 19

1. 6
2. 15
3. $\frac{1}{2}$
4. $\frac{3}{4}$
5. $\frac{1}{10}$
6. $\frac{3}{5}$
7. 0.45
8. 0.16
9. 0.78
10. 0.04
11. 8
12. 4
13. 3
14. 6.3
15. 3.5
16. 116
17. 40 students
18. 38 problems

## REVIEW 20

1. $\frac{3}{8}$
2. $\frac{1}{4}$
3. $\frac{1}{3}$
4. $\frac{1}{2}$
5. $\frac{2}{3}$
6. 1
7. $\frac{1}{6}$
8. $\frac{1}{2}$
9. $\frac{2}{3}$
10. $\frac{5}{6}$
11. $\frac{3}{13}$
12. $\frac{2}{7}$

© Scott Foresman • Addison Wesley 6

## Reteaching

Name _____

### Area of Squares and Rectangles

R 10-8

You can use formulas to find the area of a square or rectangle.

Find the area of a square that is 7.2 m on each side.

Use the formula $A = s^2$.

$A = (7.2)^2$

$A = 51.84$

The area is 51.84 $m^2$.

Find the area of a rectangle with a length ($l$) of 4 cm and a width ($w$) of 12 cm.

Use the formula $A = l \times w$.

$A = 4 \times 12$

$A = 48$

The area is 48 $cm^2$.

Find the area of each figure.

1. 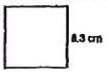


68.89 $cm^2$

2. 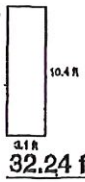


32.24 $ft^2$

3. 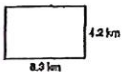


26.46 $km^2$

4. 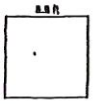


77.44 $ft^2$

5. Reasoning What is the length of a rectangle that has an area of 120 $ft^2$ and a width of 8 ft? 15 ft

6. Number Sense What is the area of a square that is 12.4 cm on each side? 153.76 $cm^2$

© Pearson Education, Inc. 6



## Reteaching

Name _____

### Customary Measurement

R 10-1

**Units of Length**

| | |
|---|---|
| foot (ft) | 1 ft = 12 in. |
| yard (yd) | 1 yd = 3 ft |
| | 1 yd = 36 in. |
| mile (mi) | 1 mi = 5,280 ft |
| | 1 mi = 1,760 yd |

**Units of Capacity**

| | |
|---|---|
| cup (c) | 1 c = 8 fluid ounces (oz) |
| pint (pt) | 1 pt = 2 c |
| quart (qt) | 1 qt = 2 pt |
| gallon (gal) | 1 gal = 4 qt |

How to change from one unit of measurement to another:

To change from larger units to smaller units in the customary system, you have to multiply.

120 yd = _____ ft

1 yd = 3 ft

120 × 3 ft = 360 ft

120 yd = 360 ft

To change from smaller units to larger ones, you have to divide.

256 oz = _____ c

1 c = 8 oz

256 ÷ 8 = 32

256 oz = 32 c

Complete.

1. 36 in. = 3 ft
2. 4 qt = 16 c
3. 5 lb = 80 oz
4. 39 ft = 13 yd
5. 1.5 mi = 7,920 ft
6. 3.5 gal = 14 qt
7. 2 T = 4,000 lb
8. 16 pt = 8 qt
9. 64 oz = 4 lb
10. 3 yd = 108 in.
11. 4 gal = 32 pt
12. 55 yd = 165 ft
13. 6.5 lb = 104 oz
14. 20 pt = 2.5 gal
15. 4.5 qt = 18 c
16. 205 yd = 615 ft

17. Reasoning A vendor at a festival sells soup for $1.25 per cup or $3.75 per quart. Which is the better buy?

$3.75 per quart is the better buy.

© Pearson Education, Inc. 6



## Reteaching

Name _____

### Metric Measurement

R 10-2

Changing from one metric unit to another:

To change from a larger unit to a smaller unit, multiply by a power of ten.

3.8 L = _____ mL

A liter is a *larger* unit than a milliliter. To change from liters to milliliters, multiply.

1 L = 1,000 mL

3.8 × 1,000 = 3,800

3.8 L = 3,800 mL

To change from a smaller unit to a larger unit, divide by a power of ten.

100 m = _____ km

The meter is a *smaller* unit than the kilometer. To change from meters to kilometers, divide.

1,000 m = 1 km

100 ÷ 1000 = 0.1

100 m = 0.1 km

Name the most appropriate metric unit for each measurement.

1. mass of a cow: kg
2. length of a carrot: cm
3. capacity of a thimble: mL

Complete.

4. 45 g = 45,000 mg
5. 3450 mL = 3.45 L
6. 4.5 m = 4,500 mm
7. 1.68 L = 1,680 mL
8. 28 cm = 280 mm
9. 7,658 g = 7.658 kg
10. 600 cm = 6 m
11. 5,000 mg = 5 g
12. 5.1 km = 5,100 m
13. 1,780 L = 1,780 mL
14. 0.780 L = 780 mL
15. 4,300 m = 4.3 km
16. 9,000 cm = 90 m
17. 8,000 mg = 8 g

18. Reasoning It is recommended that people have 1 g of calcium each day. How many milligrams of calcium is that?

1,000 mg

© Pearson Education, Inc. 6



## Reteaching

Name _____

### Measuring and Drawing Angles

R 9-2

How to measure an angle:

Step 1 Place the protractor's center on the angle's vertex.

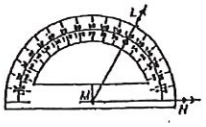

Step 2 Place the 0° mark on one side of the angle.

$\angle LMN = 60°$

Step 3 Use the scale beginning with the 0° mark to read the measurement where the other side of the angle crosses the protractor.

How to draw an angle:

Draw an angle of 52°.

Step 1 Draw a ray.

Step 2 Place the protractor's center on the endpoint. Line up the ray with the 0° mark.

Step 3 Using the scale with the 0° mark, place a point at 52°.

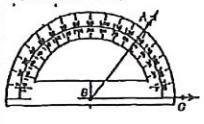

Step 4 Draw the other ray.

$\angle ABC = 52°$

Classify each angle as acute, right, obtuse, or straight. Then measure the angle.

1. 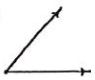

Acute; 50°

2. 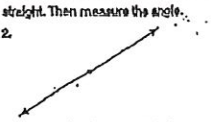

Straight; 180°

Draw an angle with each measure.

3. 45°

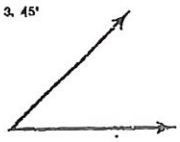

4.

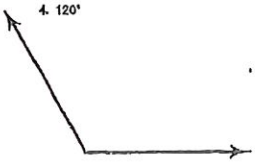

120°

© Pearson Education, Inc. 6



23

## Reteaching

Name _____

### Area of Squares and Rectangles

R 10-8

You can use formulas to find the area of a square or rectangle.

Find the area of a square that is 7.2 m on each side.

Use the formula $A = s^2$.

$A = (7.2)^2$

$A = 51.84$

The area is 51.84 $m^2$.

Find the area of a rectangle with a length ($l$) of 4 cm and a width ($w$) of 12 cm.

Use the formula $A = l \times w$.

$A = 4 \times 12$

$A = 48$

The area is 48 $cm^2$.

Find the area of each figure.

1. 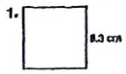


68.89 $cm^2$

2. 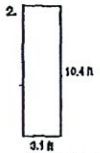


32.24 $ft^2$

3. 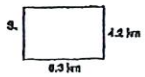


26.46 $km^2$

4. 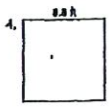


77.44 $ft^2$

5. Reasoning What is the length of a rectangle that has an area of 120 $ft^2$ and a width of 8 ft? 15 ft

6. Number Sense What is the area of a square that is 12.4 cm on each side? 153.76 $cm^2$

© Pearson Education, Inc. 6



## Reteaching

Name _____

### Customary Measurement

R 10-1

| Units of Length | | Units of Capacity | |
|---|---|---|---|
| foot (ft) | 1 ft = 12 in. | cup (c) | 1 c = 8 fluid ounces (oz) |
| yard (yd) | 1 yd = 3 ft | pint (pt) | 1 pt = 2 c |
| | 1 yd = 36 in. | quart (qt) | 1 qt = 2 pt |
| mile (mi) | 1 mi = 5,280 ft | gallon (gal) | 1 gal = 4 qt |
| | 1 mi = 1,760 yd | | |

How to change from one unit of measurement to another:

To change from larger units to smaller units in the customary system, you have to multiply.

120 yd = _____ ft

1 yd = 3 ft

120 × 3 ft = 360 ft

120 yd = 360 ft

To change from smaller units to larger ones, you have to divide.

256 oz = _____ c

1 c = 8 oz

256 ÷ 8 = 32

256 oz = 32 c

Complete.

1. 36 in. = 3 ft
2. 4 qt = 16 c
3. 5 lb = 80 oz
4. 39 ft = 13 yd
5. 1.5 mi = 7,920 ft
6. 3.5 gal = 14 qt
7. 2 T = 4,000 lb
8. 16 pt = 8 qt
9. 64 oz = 4 lb
10. 3 yd = 108 in.
11. 4 gal = 32 pt
12. 55 yd = 165 ft
13. 6.5 lb = 104 oz
14. 20 pt = 2.5 gal
15. 4.5 qt = 18 c
16. 205 yd = 615 ft

17. Reasoning A vendor at a festival sells soup for $1.25 per cup or $3.75 per quart. Which is the better buy?
$3.75 per quart is the better buy.

© Pearson Education, Inc. 6



## Reteaching

Name _____

### Metric Measurement

R 10-2

Changing from one metric unit to another:

To change from a larger unit to a smaller unit, multiply by a power of ten.

3.8 L = _____ mL

A liter is a larger unit than a milliliter. To change from liters to milliliters, multiply.

1 L = 1,000 mL

3.8 × 1,000 = 3,800

3.8 L = 3,800 mL

To change from a smaller unit to a larger unit, divide by a power of ten.

100 m = _____ km

The meter is a smaller unit than the kilometer. To change from meters to kilometers, divide.

1,000 m = 1 km

100 ÷ 1000 = 0.1

100 m = 0.1 km

Name the most appropriate metric unit for each measurement.

1. mass of a cow: kg
2. length of a carrot: cm
3. capacity of a thimble: mL

Complete.

4. 45 g = 45,000 mg
5. 3450 mL = 3.45 L
6. 4.5 m = 4,500 mm
7. 1.68 L = 1,680 mL
8. 28 cm = 280 mm
9. 7,658 g = 7.658 kg
10. 600 cm = 6 m
11. 5,000 mg = 5 g
12. 5.1 km = 5,100 m
13. 1.780 L = 1,780 mL
14. 0.780 L = 780 mL
15. 4,300 m = 4.3 km
16. 9,000 cm = 90 m
17. 8,000 mg = 8 g

18. Reasoning It is recommended that people have 1 g of calcium each day. How many milligrams of calcium is that?
1,000 mg

© Pearson Education, Inc. 6



## Reteaching

Name _____

### Measuring and Drawing Angles

R 9-2

How to measure an angle:

Step 1 Place the protractor's center on the angle's vertex.

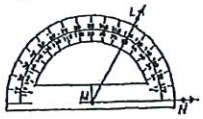

Step 2 Place the 0° mark on one side of the angle.

$\angle LMN = 60°$

Step 3 Use the scale beginning with the 0° mark to read the measurement where the other side of the angle crosses the protractor.

How to draw an angle:

Draw an angle of 52°.

Step 1 Draw a ray.

Step 2 Place the protractor's center on the endpoint. Line up the ray with the 0° mark.

Step 3 Using the scale with the 0° mark, place a point at 52°.

Step 4 Draw the other ray.

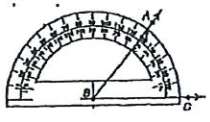


$\angle ABC = 52°$

Classify each angle as acute, right, obtuse, or straight. Then measure the angle.

1. 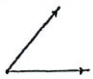

Acute; 50°

2. 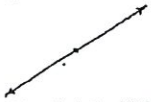

Straight; 180°

Draw an angle with each measure.

3. 45°

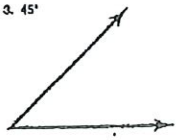

4.

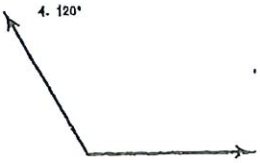

120°

© Pearson Education, Inc. 6



285

## Reteaching

Name _____

# Multiplying Fractions

R 5-2

Find $\frac{3}{4} \times \frac{2}{7}$.

**One Way**

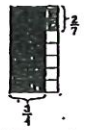

Draw a picture. Simplify if possible.

8 of the 28 squares have overlapping shading.

So, $\frac{3}{4} \times \frac{2}{7} = \frac{8}{28}$.

Simplify $\frac{8}{28}$ to $\frac{2}{14}$.

**Another Way**

Multiply the numerators and denominators. Simplify if possible.

$\frac{3}{4} \times \frac{2}{7}$

$= \frac{3 \times 2}{4 \times 7} = \frac{6}{28}$

$= \frac{3}{14}$

**Simplify First**

Find the GCF of any numerator and any denominator.

The GCF of 2 and 4 is 2. Divide 2 and 4 by the GCF.

$\frac{3}{\cancel{4}_{2}} \times \frac{\cancel{2}^{1}}{7} = \frac{3}{14}$

Write an equation for each picture.

1. 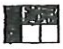

$\frac{1}{3} \times \frac{1}{2} = \frac{1}{6}$

2. 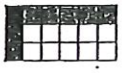

$\frac{1}{6} \times \frac{1}{3} = \frac{1}{18}$

Find each product. Simplify if possible.

3. $\frac{1}{4} \times \frac{1}{3} = \frac{1}{4}$

4. $\frac{5}{6} \times \frac{7}{10} = \frac{7}{12}$

5. $\frac{1}{5} \times \frac{3}{2} = \frac{3}{10}$

6. $\frac{1}{3} \times \frac{4}{2} = \frac{2}{9}$

7. Number Sense Can you simplify before multiplying $14 \times \frac{25}{27}$? Explain.

No, because there is no common factor to divide by

© Pearson Education, Inc.



25